Last Name	First Name	MI

Student ID Number:

Circle the name of your TA: MIKE ROB

Discussion Section – Day: Time:

Total Score

35

/ 30

Chem 30B Spring 2004

QUIZ #1 KEY

(15 Min)

Weds April 14th

INTERPRETATION OF THE QUESTIONS IS PART OF THE EXAM – DO NOT ASK FOR THE QUESTIONS TO BE EXPLAINED TO YOU

USE CAPITAL LETTERS WHEN FILLING IN THE BOXES AND BE CLEAR – IF WE CAN'T FIGURE OUT WHAT A LETTER IS, IT WILL AUTOMATICALLY BE GRADED AS INCORRECT

****DO NOT OPEN THIS EXAM UNTIL INSTRUCTED TO DO SO****

Q	1	2	3	4	5	6	7	8	9	10	Total
	C	D	D	D	E	A	D	D	B	D	30

ANSWER TO BONUS QUESTION

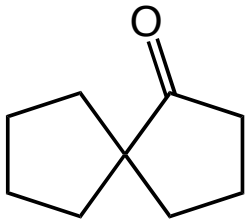

5

The fool doth think he is wise, but the wise man knows himself to be a fool – William Shakespeare

---

Questions 1–10 are worth **3** points each. The bonus is worth **5** points.

1. Which of the following chemical compounds will deprotonate an alcohol (R–OH) to give the corresponding sodium alkoxide species ($R–O^- Na^+$)?

A NaSH

B NaCN

C $NaNH_2$

D All of the above

E None of the above

2.

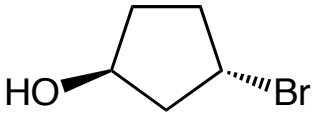

What is the correct name of the compound shown below?

A (1S, 3R)-3-bromocyclopentan-1-ol

B (1S, 3S)-1-bromocyclopentan-3-ol

C (1R, 3S)-1-bromocyclopentan-3-ol

D (1S, 3S)-3-bromocyclopentan-1-ol

E (1R, 3S)-3-bromocyclopentan-1-ol

3. What is the MAJOR product of the bromination reaction shown below?

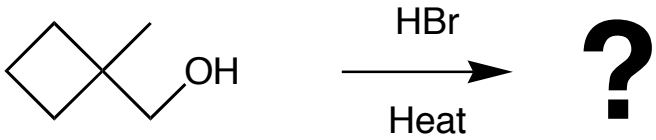

A

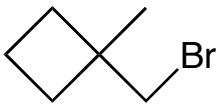

B

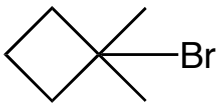

C

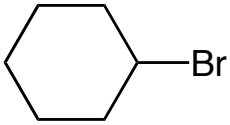

D

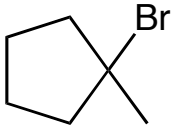

E

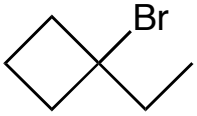

4. What is the correct chemical structure for propyl tosylate?

A

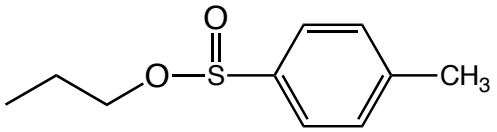

B

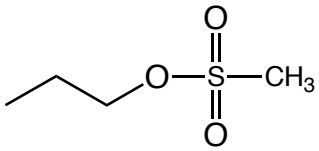

C

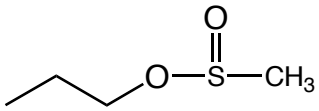

D

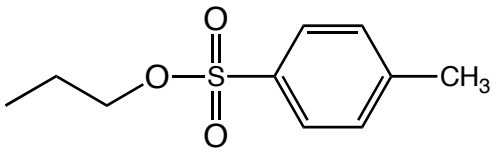

E

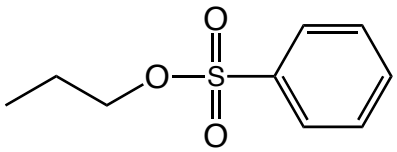

5.

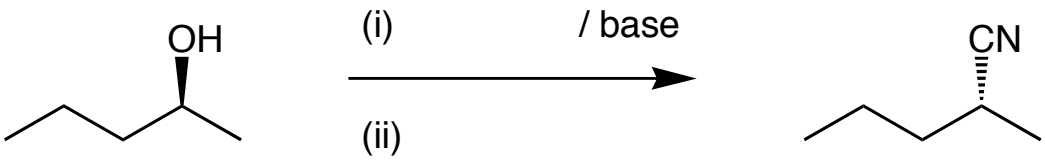

In the reaction scheme shown below, what are the reagents necessary for the exact transformation as shown?

A	(i) TsCl	(ii) $NaNH_2$
B	(i) PCl_3	(ii) KCN
C	(i) H_3PO_4	(ii) HCN
D	(i) PBr_3	(ii) $K_2Cr_2O_7$
E	(i) MsCl	(ii) KCN

6.

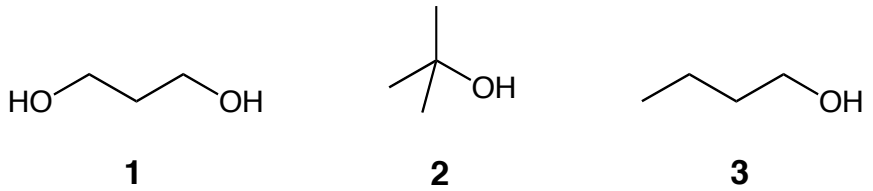

What is the correct order of boiling points from LOWEST to HIGHEST of the following alcohols?

A 2, 3, 1

B 3, 2, 1

C 3, 1, 2

D 1, 2, 3

E 1, 3, 2

7.

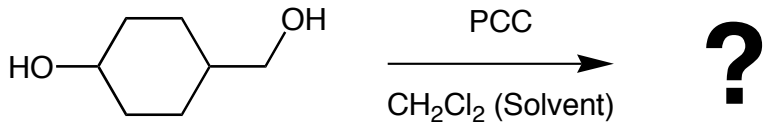

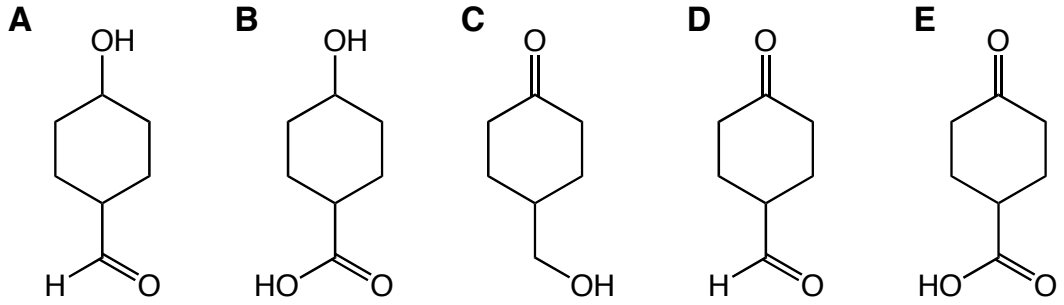

What is the product of the pyridinium chlorochromate (PCC) oxidation shown below?

8.

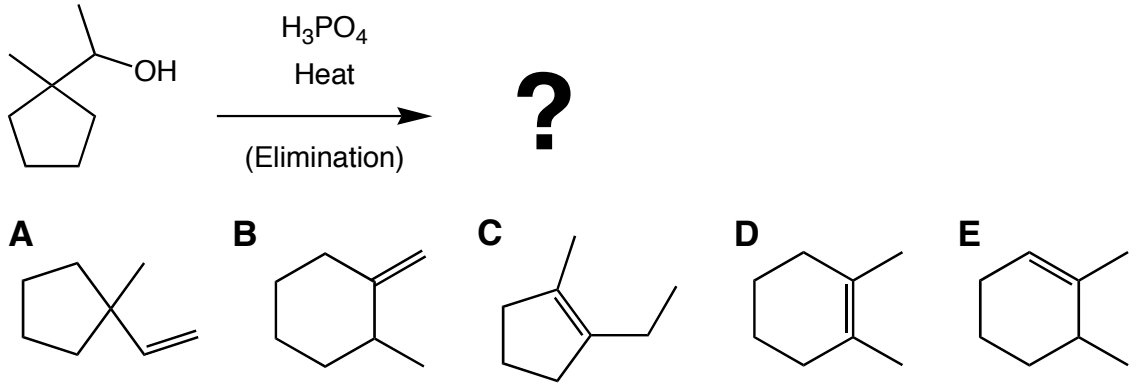

What is the major product of the acid-catalyzed dehydration (elimination) reaction shown below?

9. When a primary or secondary alcohol is oxidized with chromic acid (H_2CrO_4), the first step of the mechanism involves the formation of a species called a chromate ester – what is the oxidation state of the Cr atom in this species?

A VII

B VI

C V

D IV

E III

10. What is the chemical structure of (2E)-3,7-dimethylocta-2,6-dien-1-ol?

A

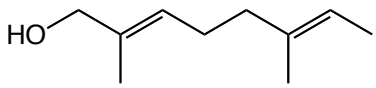

B

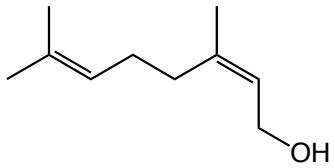

C

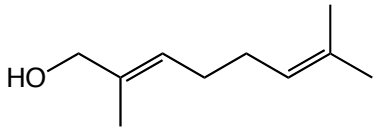

D

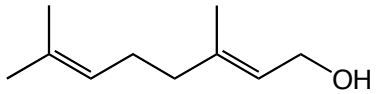

E

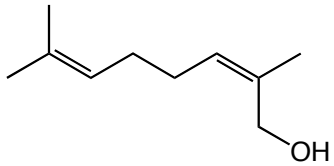

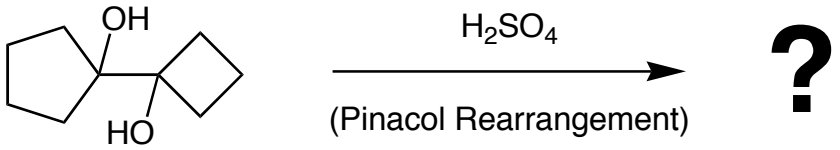

BONUS QUESTION: What is the product of the Pinacol rearrangement shown below? Write your answer (just the structure) clearly in the box provided on the cover sheet to this quiz. There will be NO partial credit – either your structure is right or wrong. The next blank page can be used for working through the problem, but do not hand that part in.

Otherwise Blank Page