CHEM 30A
FALL 2004

HYBRIDIZATION

(1) In each structure below, what is the hybridization of the arrowed atom?

e.g.

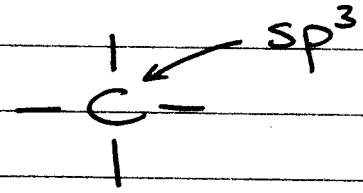

a)

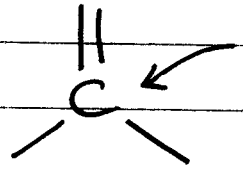

b)

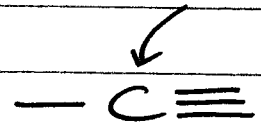

c)

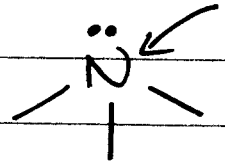

d)

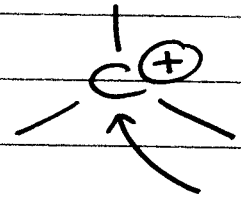

e)

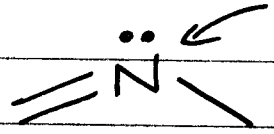

f)

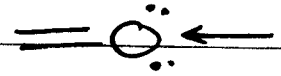

g)

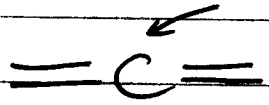

h)

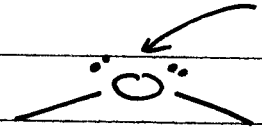

i)

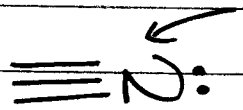

j)

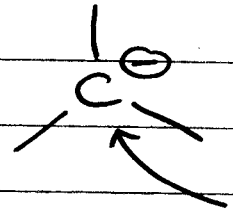

(2)

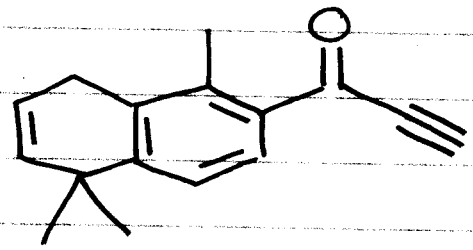

What is the hybridization of each carbon atom in the structure below?

(3)

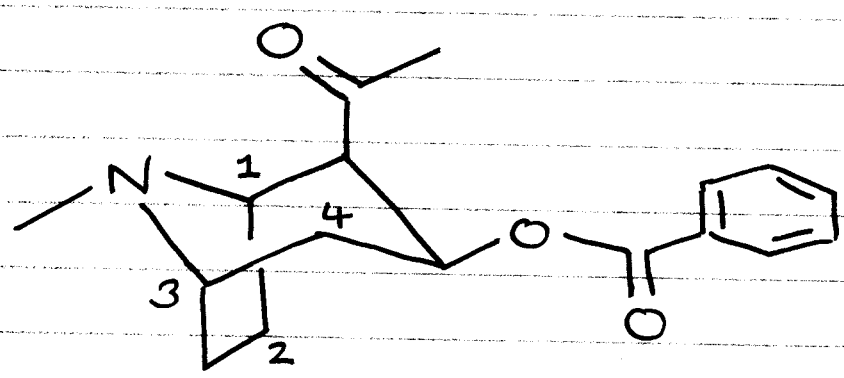

The molecular structure of cocaine is shown below, what is the hybridization of each non-hydrogen atom?

NOTE: Carbon atom 1 is bonded to carbon atom 2, there is a break in the bond to show that it is behind the bond going from 3 to 4.
REMEMBER - Molecules are 3-DIMENSIONAL